図形・測量編

図形 A1

（　　学年）　〔名前　　〕

正方形（せいほうけい）

・指（ゆび）で、なぞりなさい。
・頂点（ちょうてん）と 辺（へん）を 言いなさい。

（　　月　　日）

（　　学年）　〔名前　　〕

長方形（ちょうほうけい）

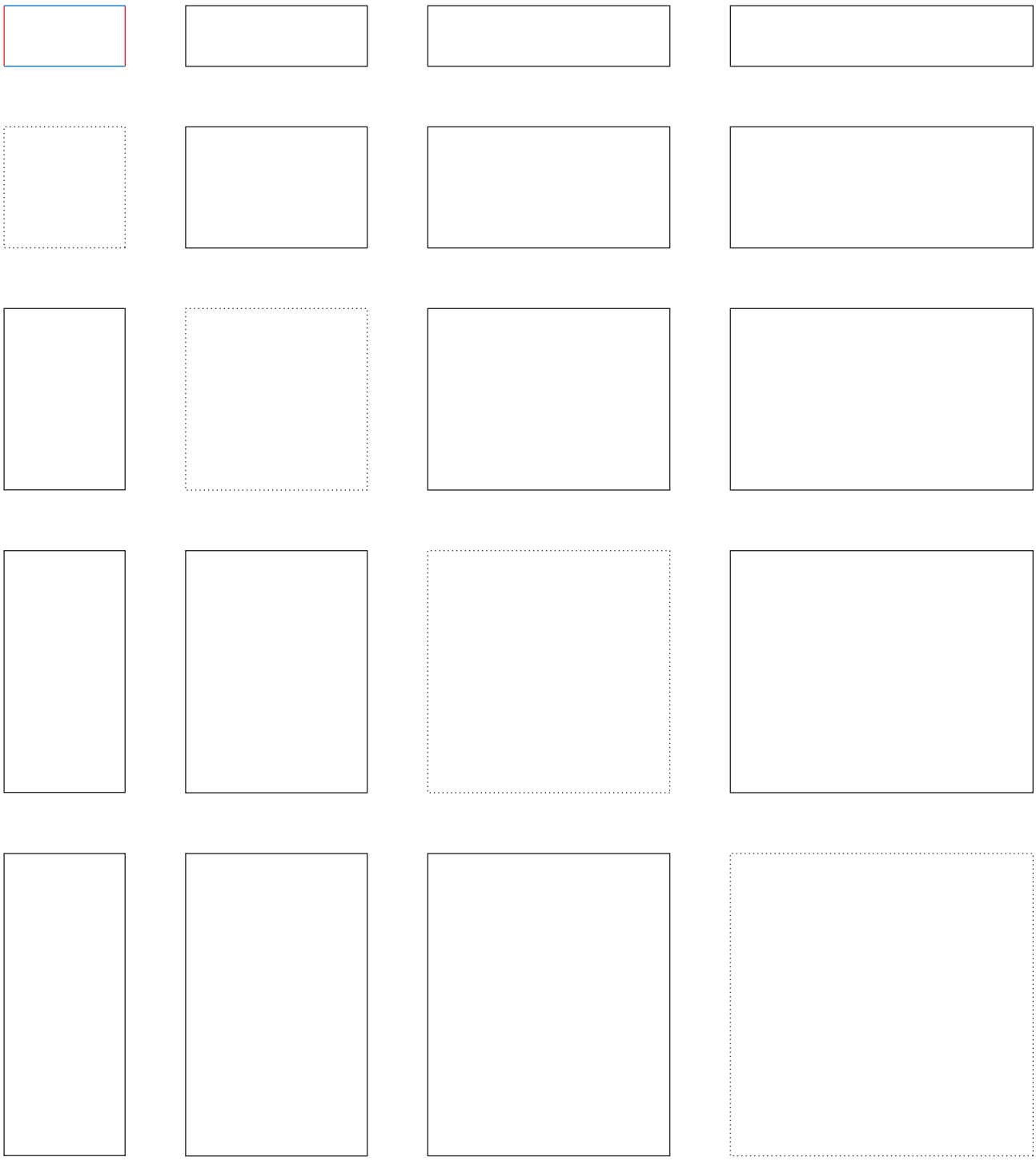

（点線（てんせん）は正方形）

・指（ゆび）で、なぞりなさい。
・頂点（ちょうてん）と 辺（へん）を言いなさい。

＊上のそれぞれの長方形で
　同じ長さの辺に、同じ色をつけなさい。

（　　学年）　〔名前　　〕

正三角形（せいさんかくけい）

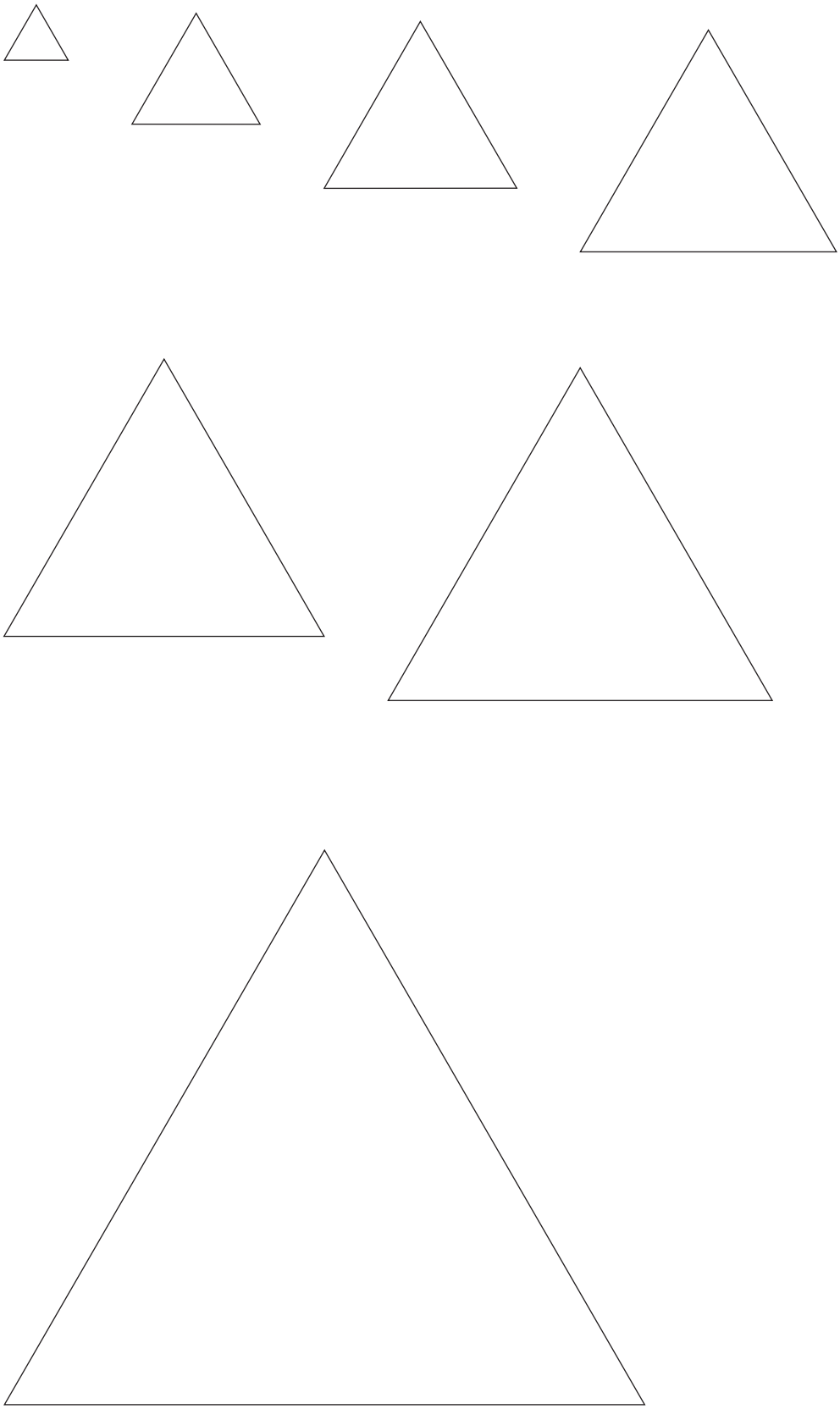

・指（ゆび）で、なぞりなさい。
・頂点（ちょうてん）と 辺（へん）を 言いなさい。

（　　学年）　〔名前　　〕

直角三角形（ちょっかくさんかくけい）

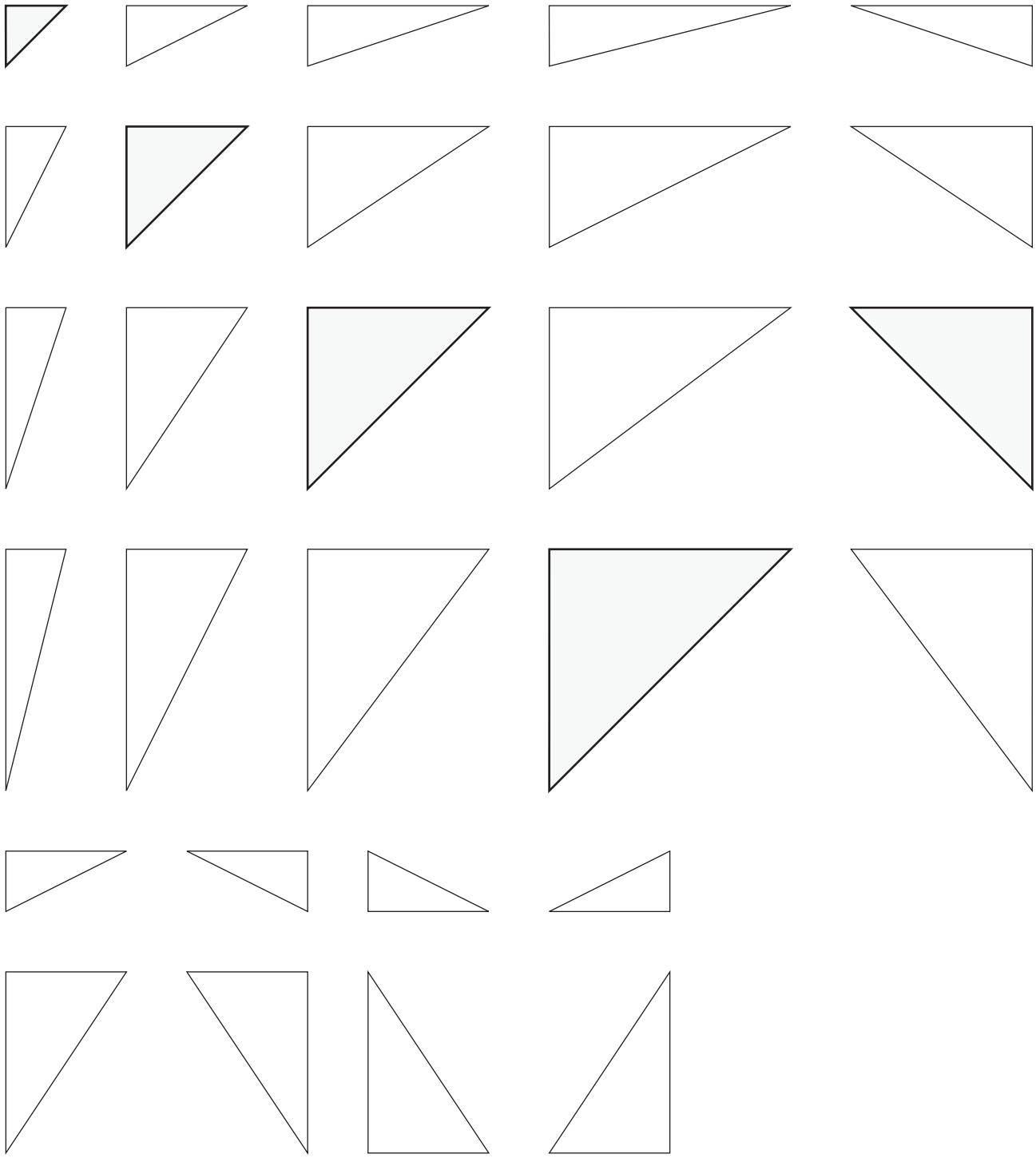

なぞりなさい。

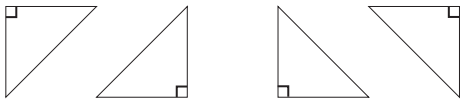

＊上の直角三角形に
直角のところに
右のような印をつけなさい。

（　　月　　日）

（　　学年）　〔名前　　〕

二等辺三角形（にとうへんさんかくけい）

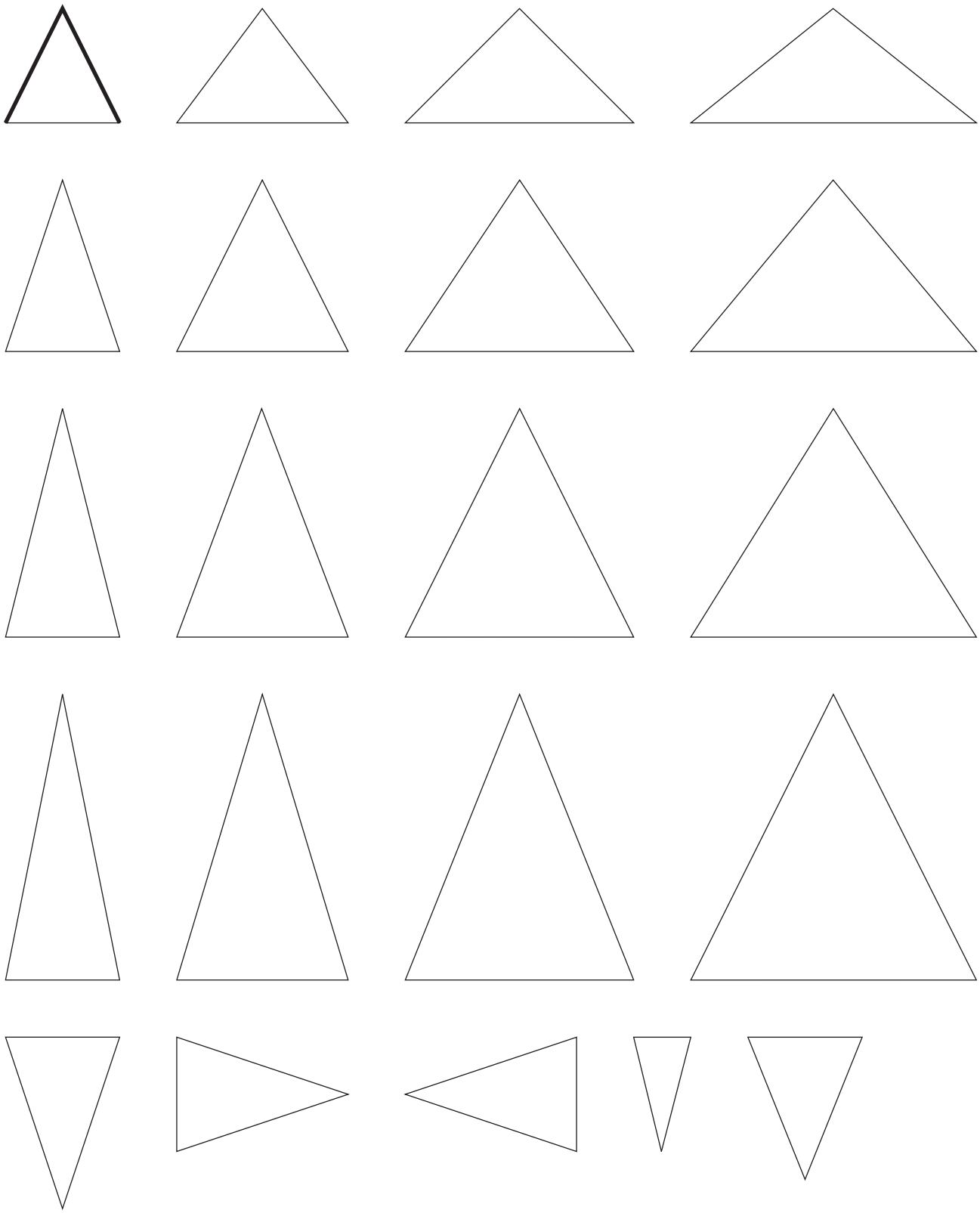

なぞりなさい。

＊上の二等辺三角形の
同じ長さの線を太くしなさい。

（　　月　　日）

（　　学年）　〔名前　　〕

直角二等辺三角形（ちょっかくにとうへんさんかくけい）

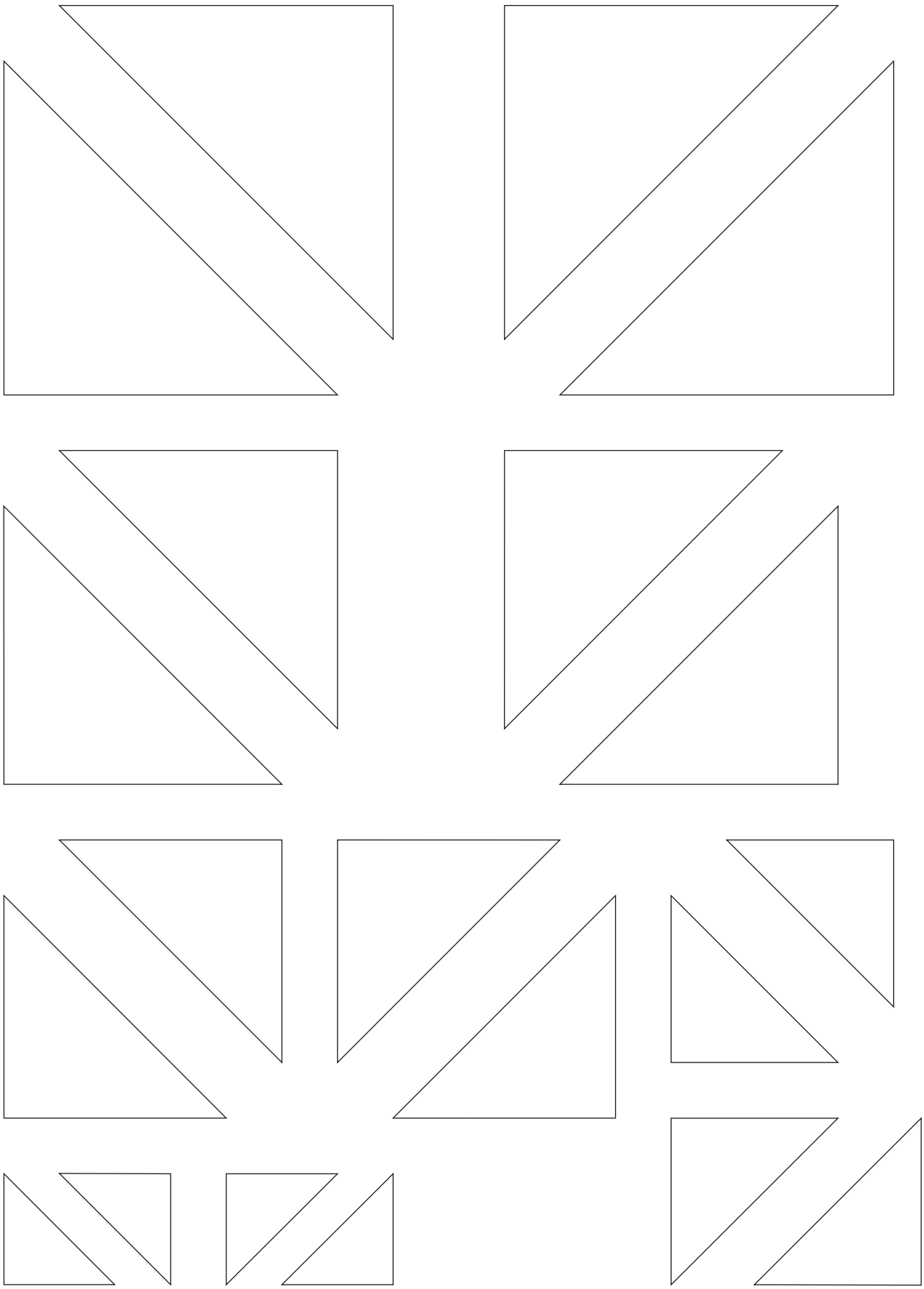

なぞりなさい。

＊ 同じ長さの線を、太くしなさい。
＊ 直角の印をつけなさい。

（　　月　　日）

（　　学年）　〔名前　　〕

正多角形（せいたかくけい）

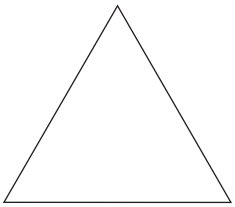

なぞりなさい。

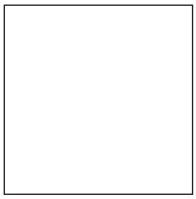

正 三角形
せい さんかくけい

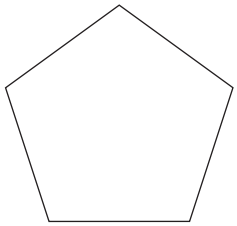

正方形
せいほうけい

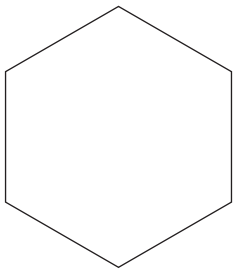

正 五角形
せい ご かくけい

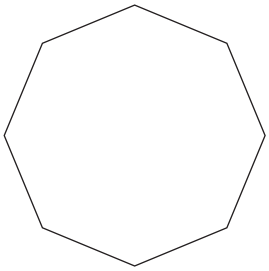

正 六角形
せい ろくかくけい

正 八角形
せい はちかくけい

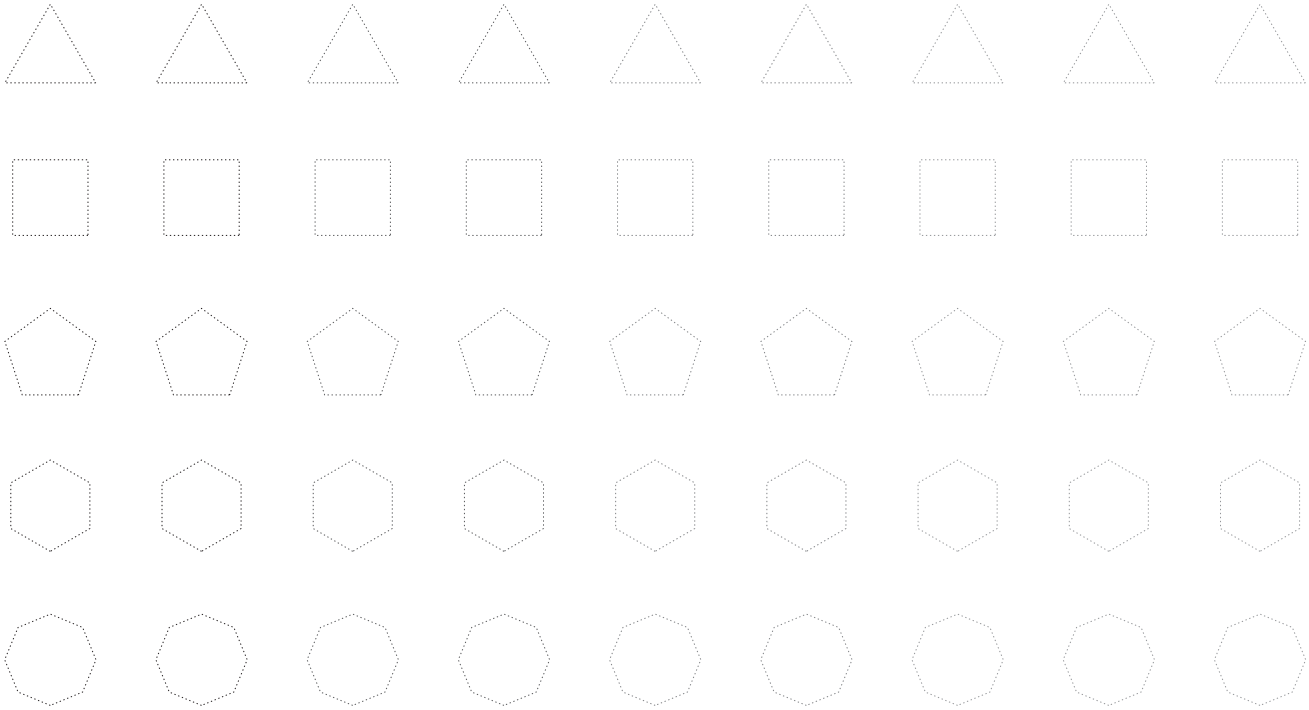

えんぴつで、なぞりなさい。

（　　月　　日）

（　　学年）　〔名前　　〕

平行四辺形（へいこうしへんけい）

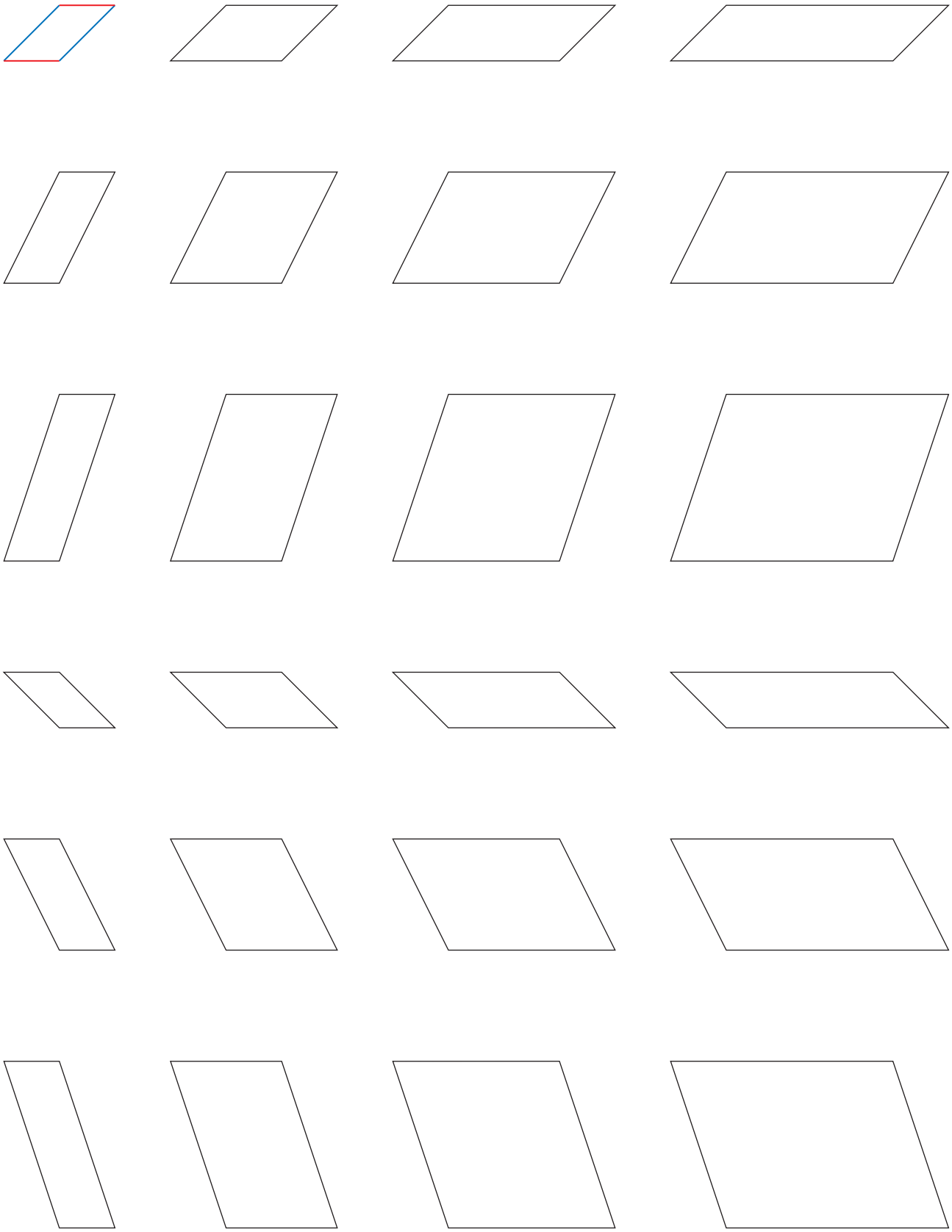

なぞりなさい。
同じ長さは、同じ色で表しなさい。

（　　学年）　〔名前　　〕

菱形（ひしがた）

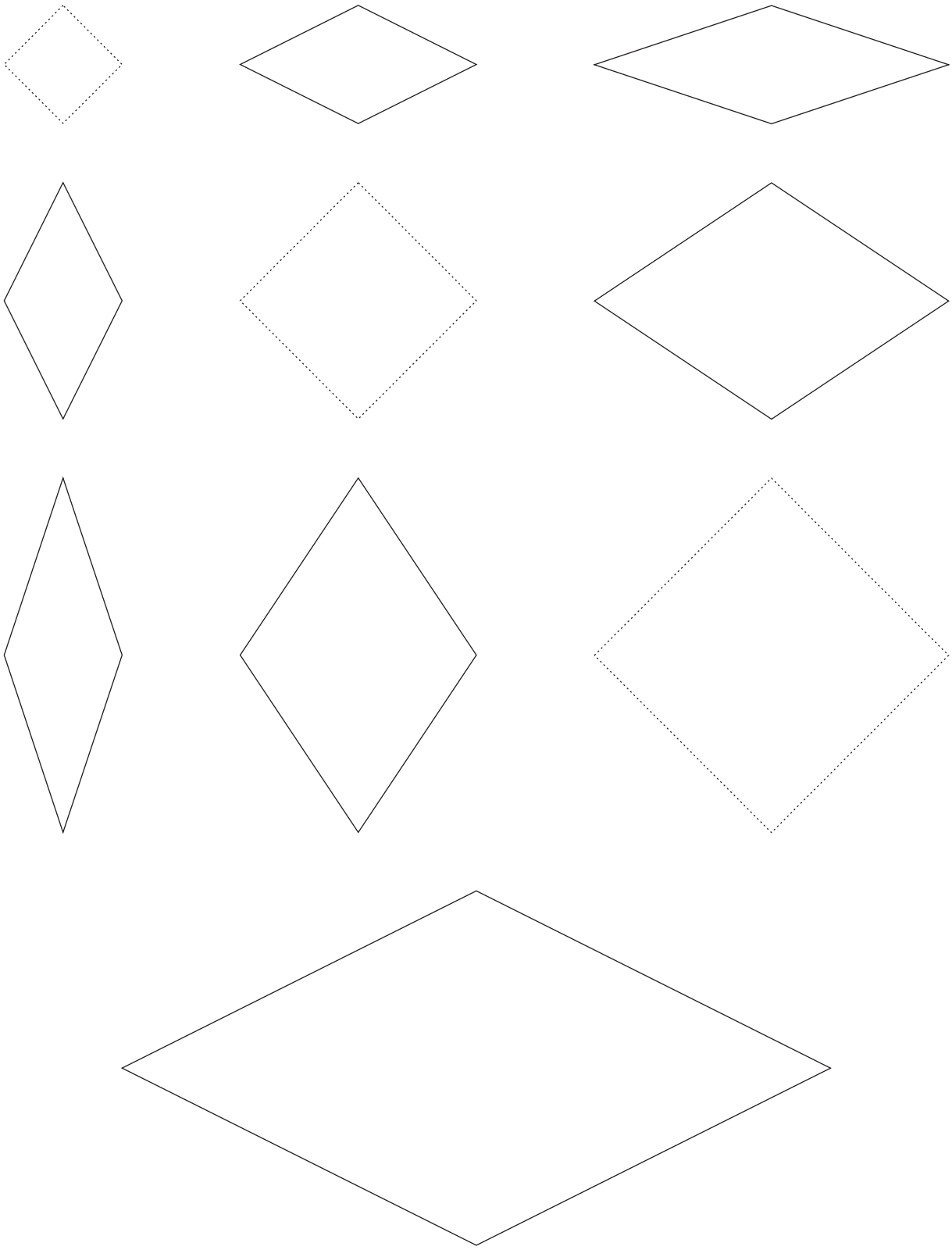

（点線は正方形とも言う。）　なぞりなさい。

（　　月　　日）

（　　学年）　〔名前　　〕

台形（だいけい）

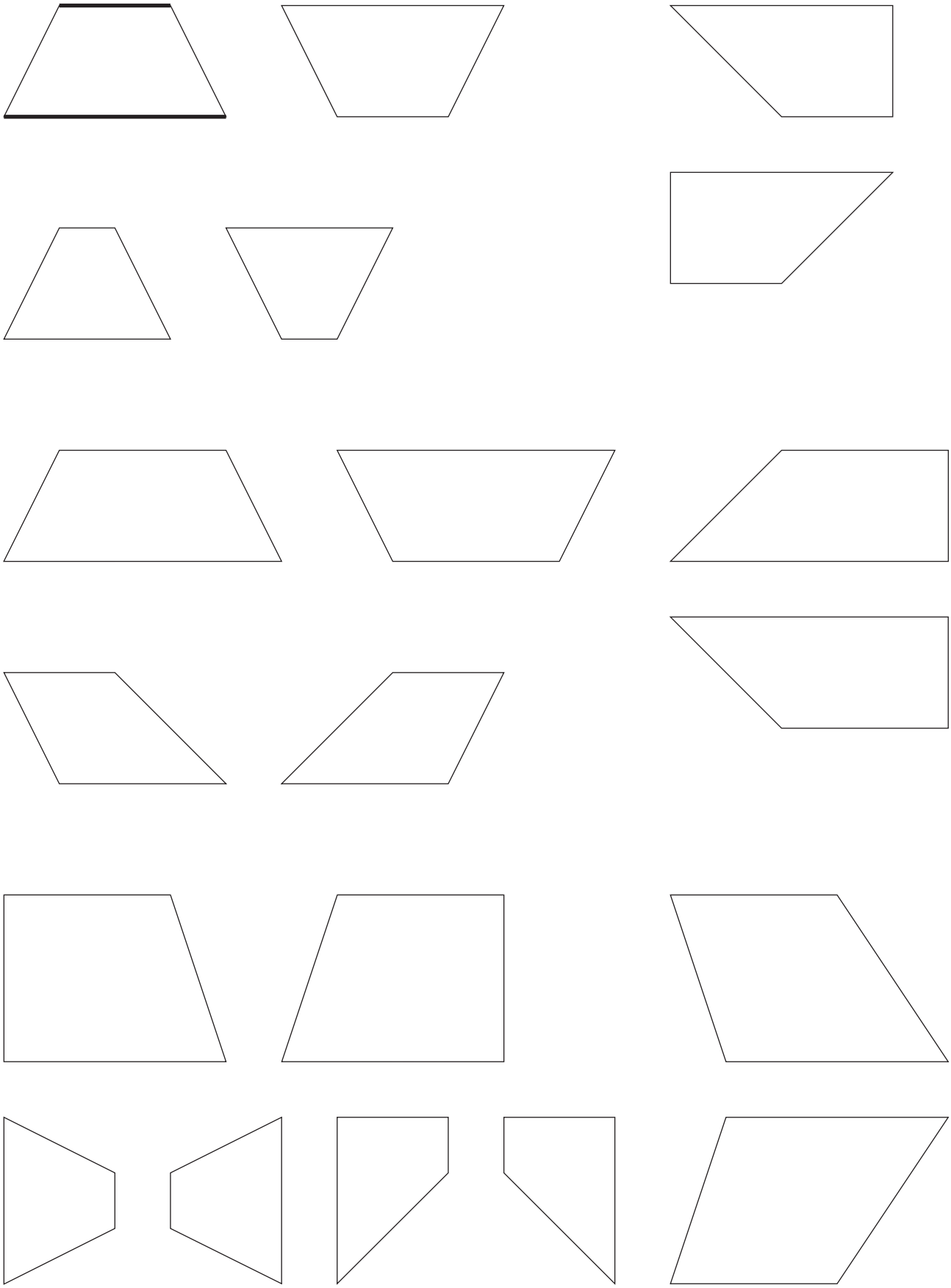

なぞりなさい。
同じ向きの線を太くしなさい。